Ring a group of ten. Write how many tens and ones. Write the number.

3.

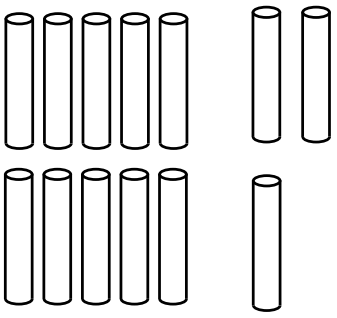

☐ ten and ☐ ones = ☐

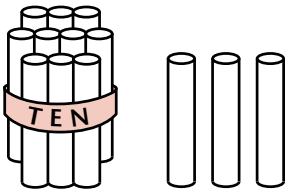

thirteen

4.

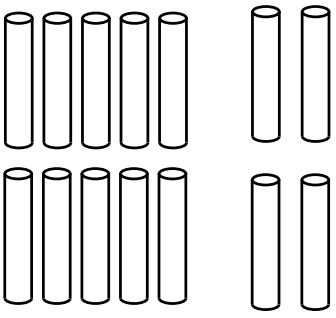

☐ ten and ☐ ones = ☐

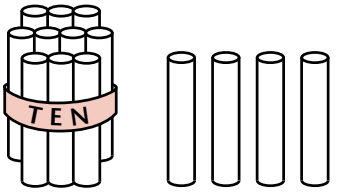

fourteen

5.

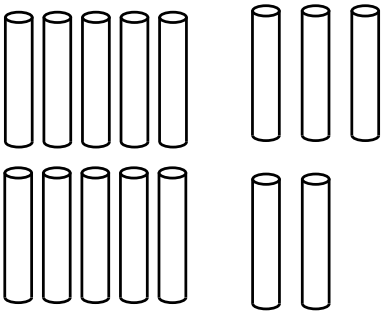

☐ ten and ☐ ones = ☐

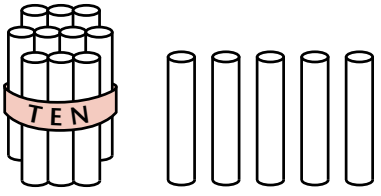

fifteen

Problem Solving
Reasoning

6. How many ones are in **7**? _____ How many tens? _____

★ Test Prep

Which number has the number of tens and ones? Mark the space under your answer.

7 **1 ten and 2 ones**

12	21	2	10
○	○	○	○

Copyright © Houghton Mifflin Company. All rights reserved.