# Make New Shapes

**CA Standard**
KEY MG 2.2

**Shapes can be combined to make new shapes. As an example, I can take 2 triangles and join them along a side to get a quadrilateral.**

In the following, express each shape as a combination of shapes with fewer sides or vertices. Draw a picture showing how to combine the shapes, and name the shapes you used.

| | | | |
|---|---|---|---|
| 1. | 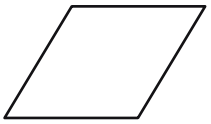 | | |
| 2. | 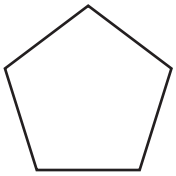 | | |
| 3. | 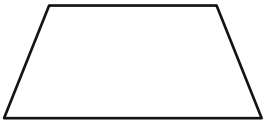 | | |
| 4. | 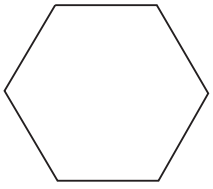 | | |

Math Journal **Writing and Reasoning** Which shape does not match the others, and why? 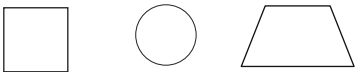

_____

_____

_____



Copyright © Houghton Mifflin Company. All rights reserved.