Name _____ Date _____

Practice 4.3

Make a Pictograph

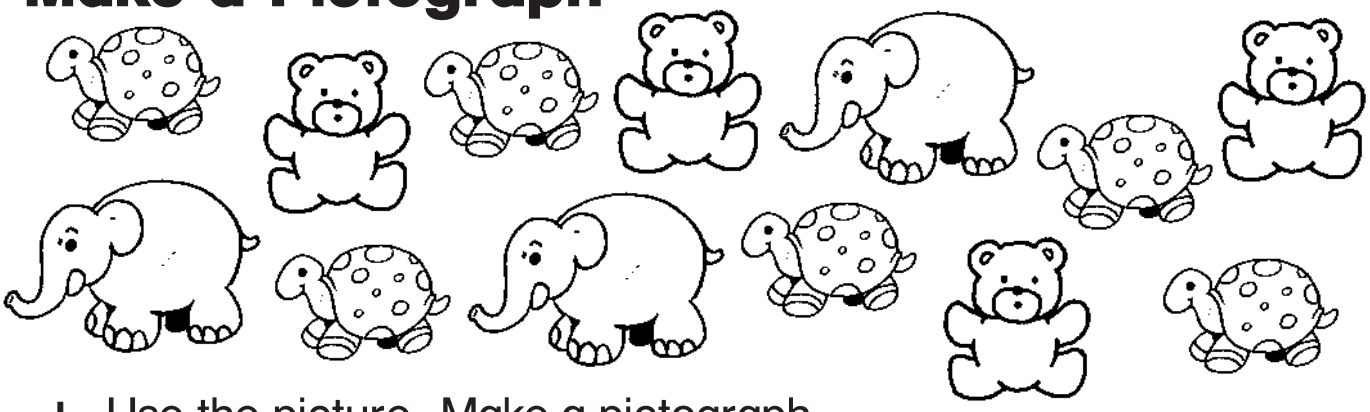

1. Use the picture. Make a pictograph.

	Toys

Use the pictograph to solve.

2. How many more 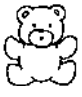 than 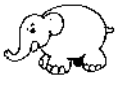 are there?

_____ more

3. How many 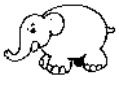 and 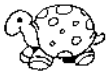 are there?

_____

Test Prep

Fill in the ○ for the correct answer. NH means Not Here.

4. How many 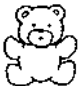 and 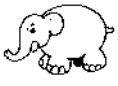 are there in all?

10	6	8	NH
○	○	○	○

Copyright © Houghton Mifflin Company. All rights reserved.