Challenge

Name _____

Numbers 11 – 20

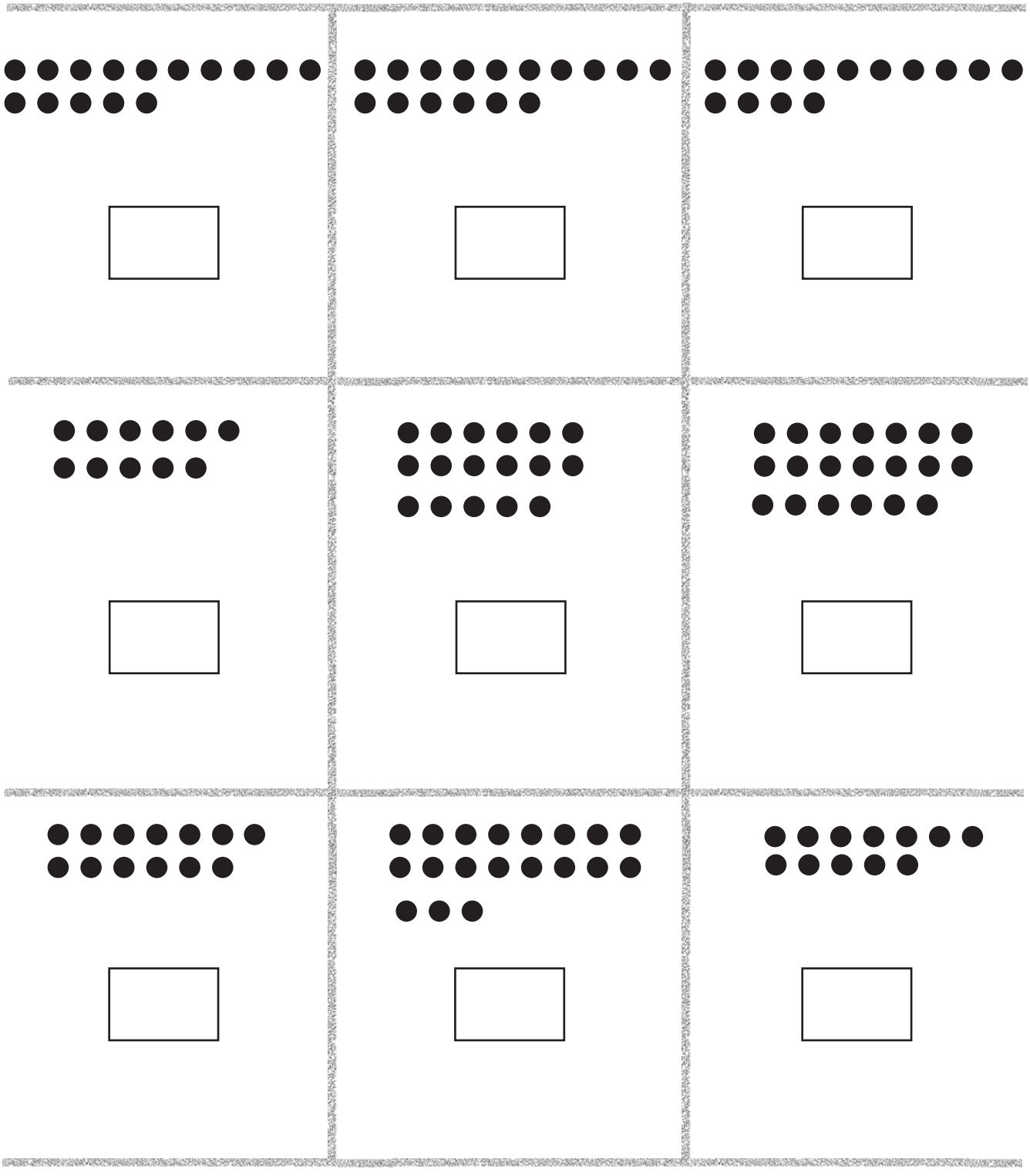

Ring 10 dots and count on to find how many in all. Write the number.

4–5

Challenge

Name _____

Numbers 11 – 20

Ring 10 dots and count on to find how many in all. Write the number.

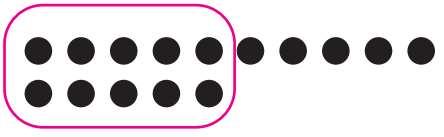

15

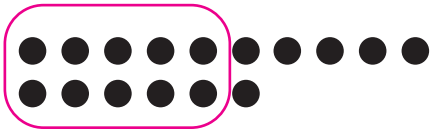

16

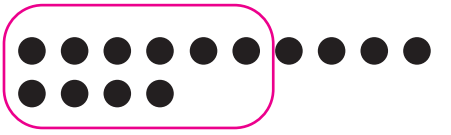

14

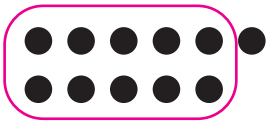

11

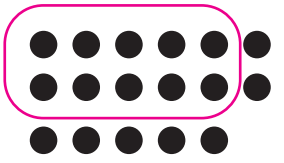

17

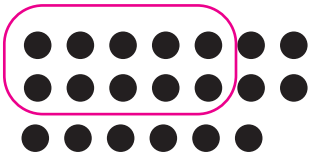

20

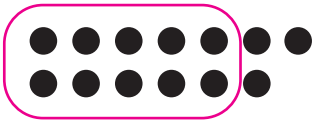

13

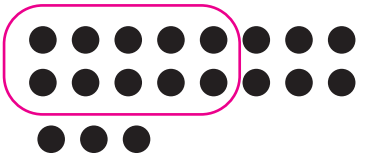

19

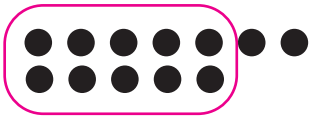

12