3–2 Name _____

Challenge

Groups of 10

Count and ring groups of 10. Write how many tens. Write how many more. Write how many in all.

1.

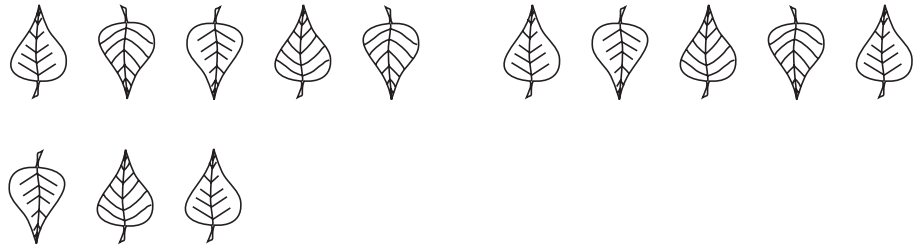

☐ ten ☐ more ☐

2.

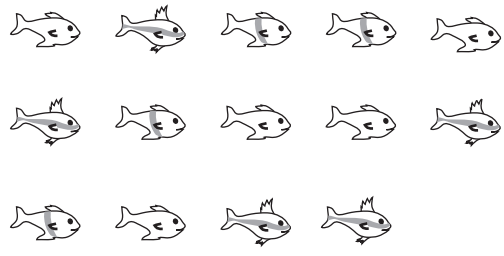

☐ ten ☐ more ☐

3.

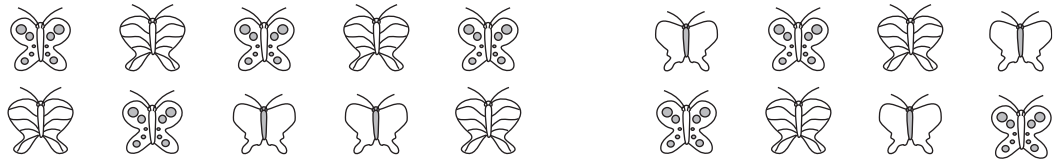

☐ ten ☐ more ☐

Copyright © Houghton Mifflin Company. All rights reserved.

3–2 Name _____

Challenge

Groups of 10

Count and ring groups of 10. Write how many tens. Write how many more. Write how many in all.

1.

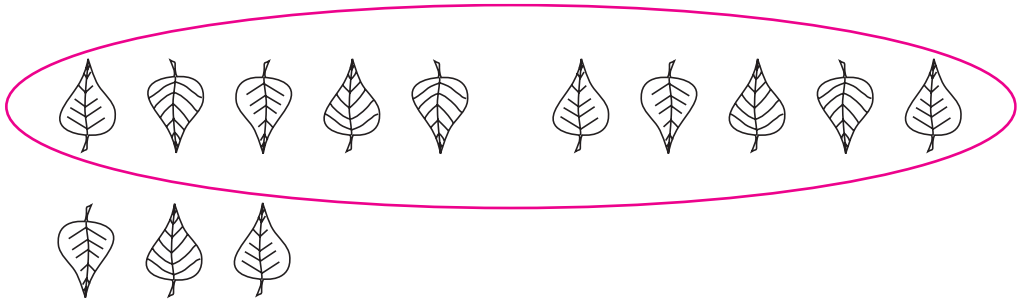

1 ten 3 more 13

2.

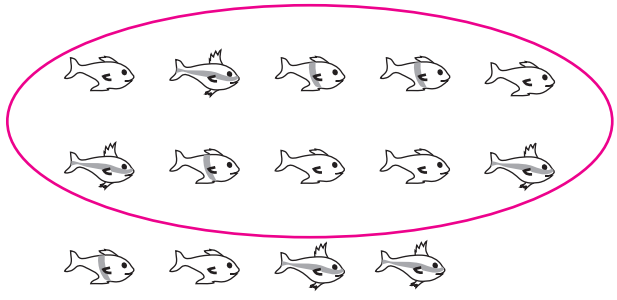

1 ten 4 more 14

3.

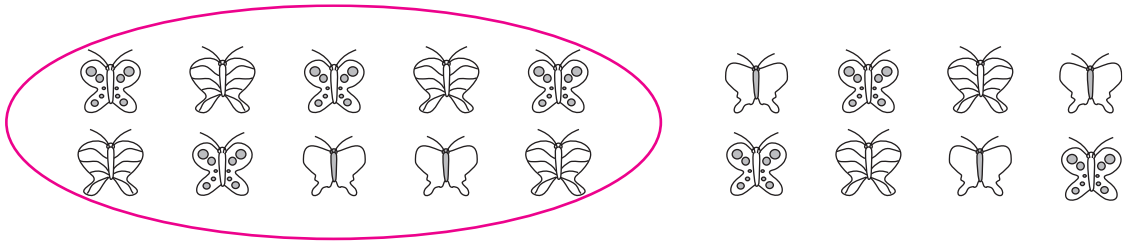

1 ten 8 more 18

Copyright © Houghton Mifflin Company. All rights reserved.

3–2 Name _____

Challenge

Groups of 10

Count and ring groups of 10. Write how many tens. Write how many more. Write how many in all.

1.

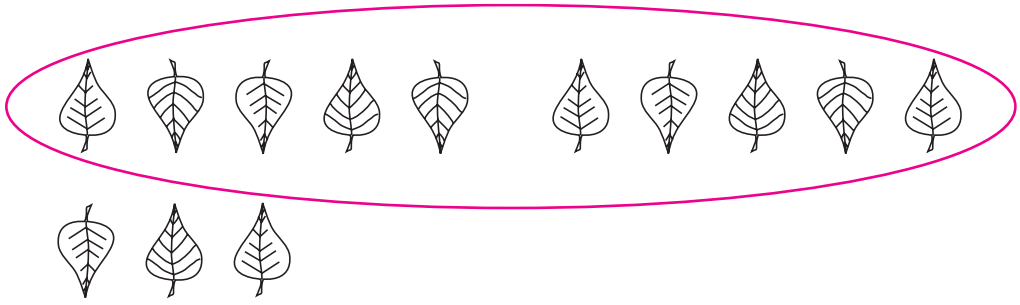

1 ten 3 more 13

2.

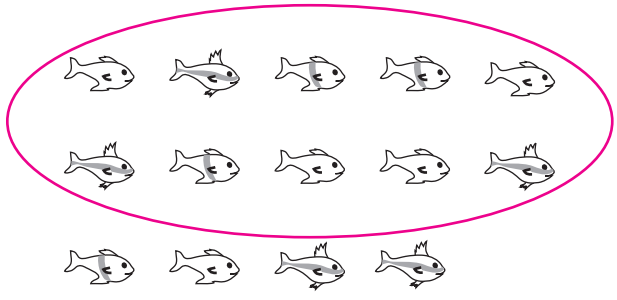

1 ten 4 more 14

3.

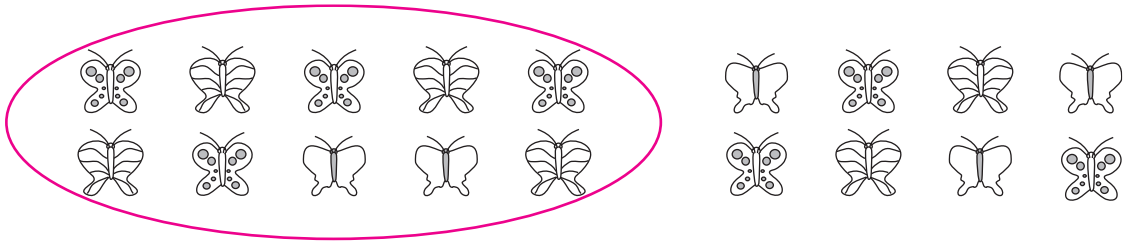

1 ten 8 more 18

Copyright © Houghton Mifflin Company. All rights reserved.