3–1 Name _____

Challenge

Model Addition

Tell a story about how the picture shows adding more. Write an addition equation for each.

1.

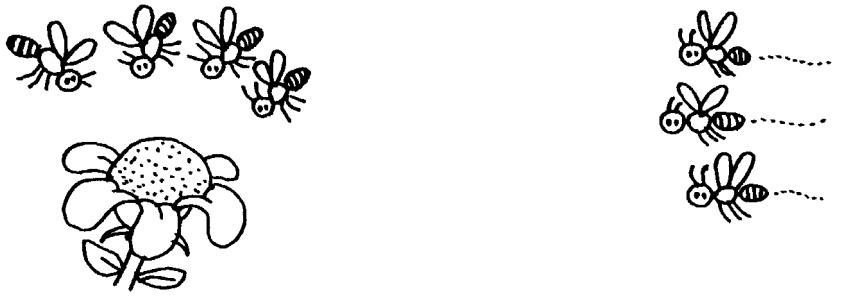

_____

2.

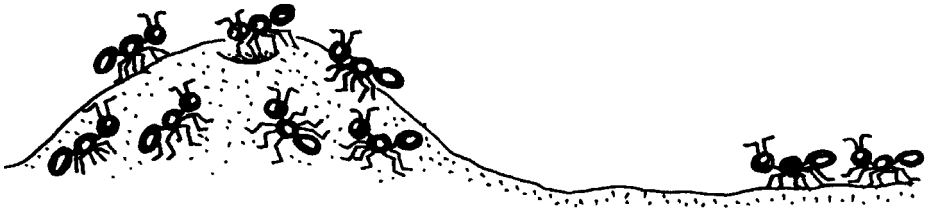

_____

3.

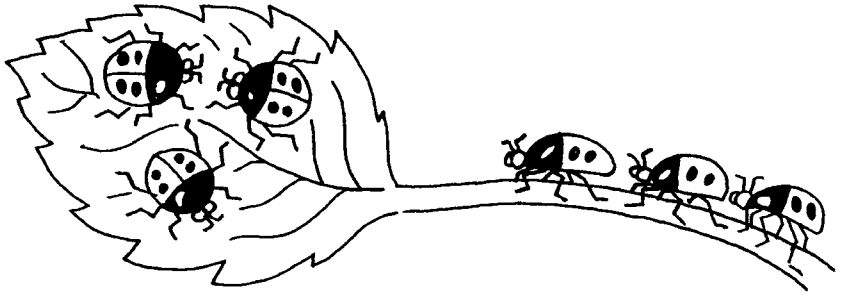

_____

4.

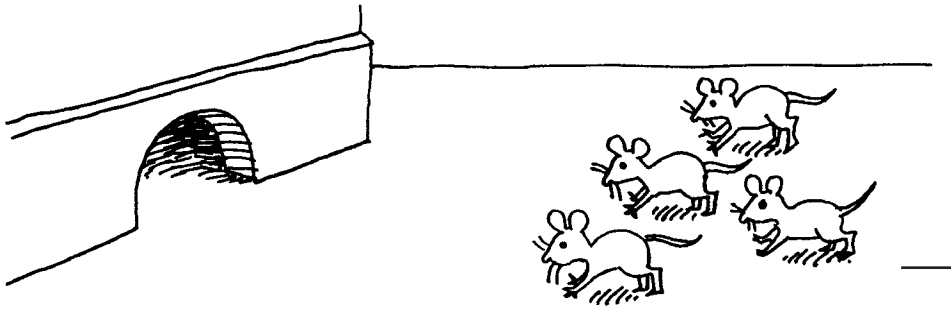

_____

Copyright © Houghton Mifflin Company. All rights reserved.

3–1 Name _____

Challenge

Model Addition

Tell a story about how the picture shows adding more. Write an addition equation for each.

1.

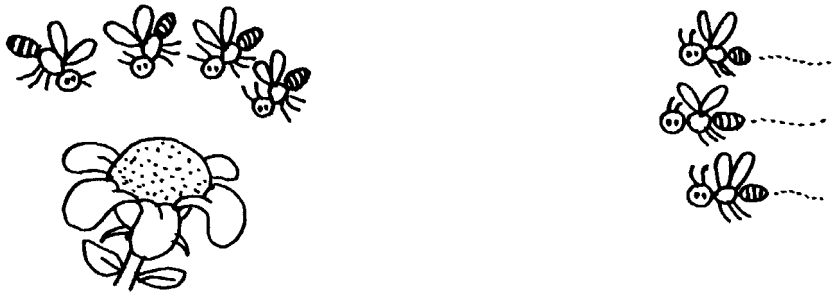

4 + 3 = 7

2.

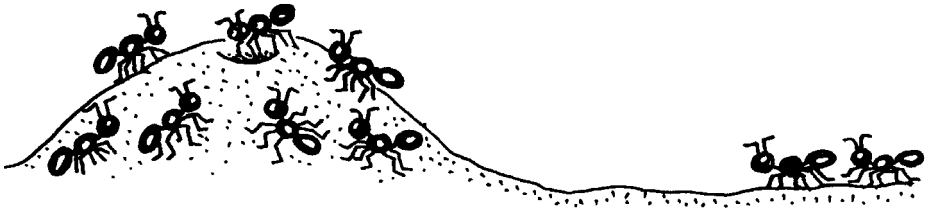

7 + 2 = 9

3.

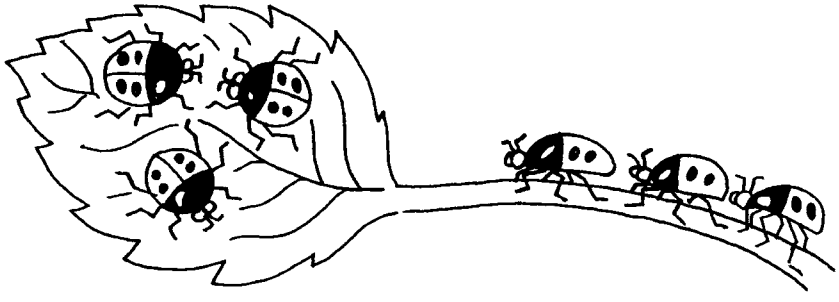

3 + 3 = 6

4.

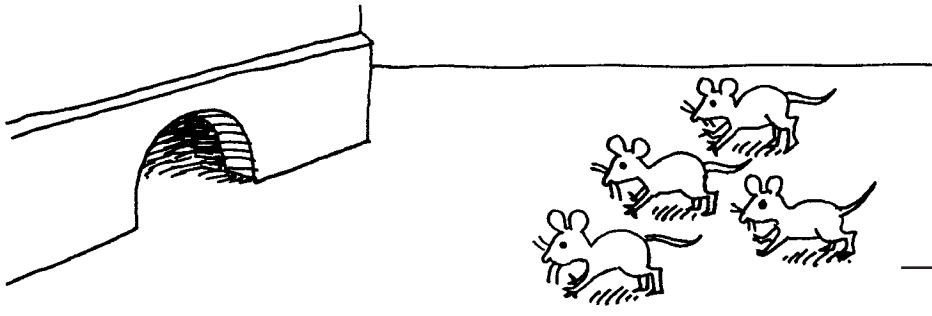

0 + 4 = 4

Copyright © Houghton Mifflin Company. All rights reserved.