Name _____

Challenge

Penny

Count the pennies in each group. Draw a line to show what you can buy with each set.

1.

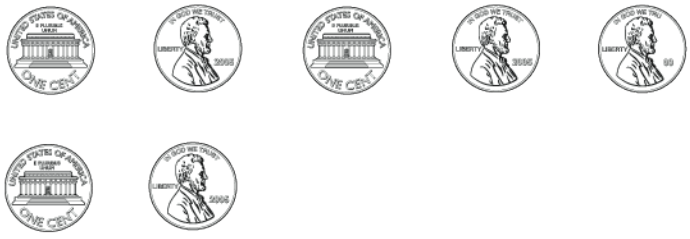

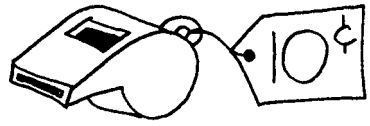

2.

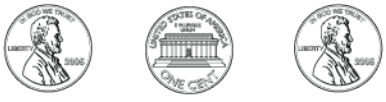

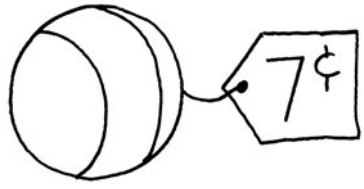

3.

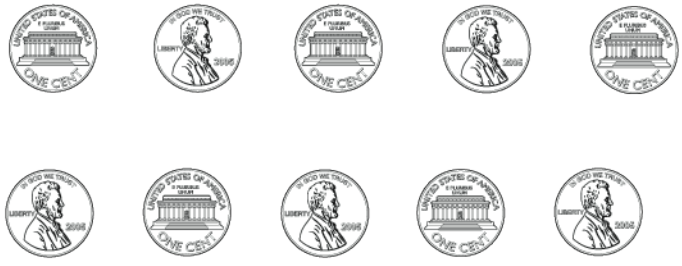

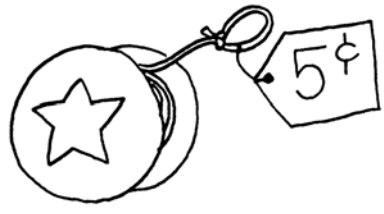

4.

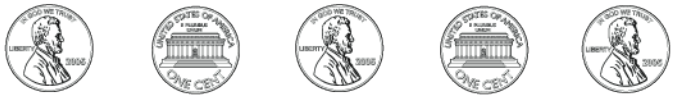

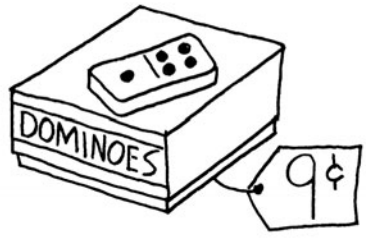

5.

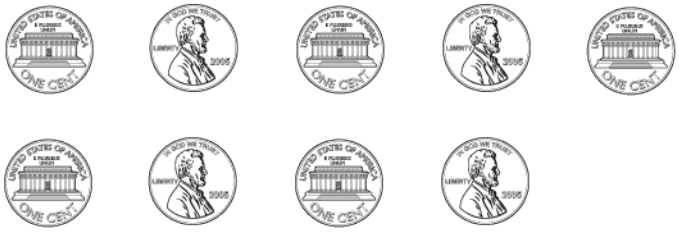

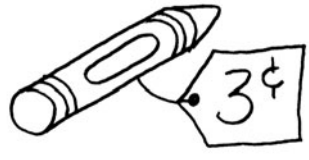

Copyright © Houghton Mifflin Company. All rights reserved.

Name _____

Challenge

Penny

Count the pennies in each group. Draw a line to show what you can buy with each set.

1.

2.

3.

4.

5.

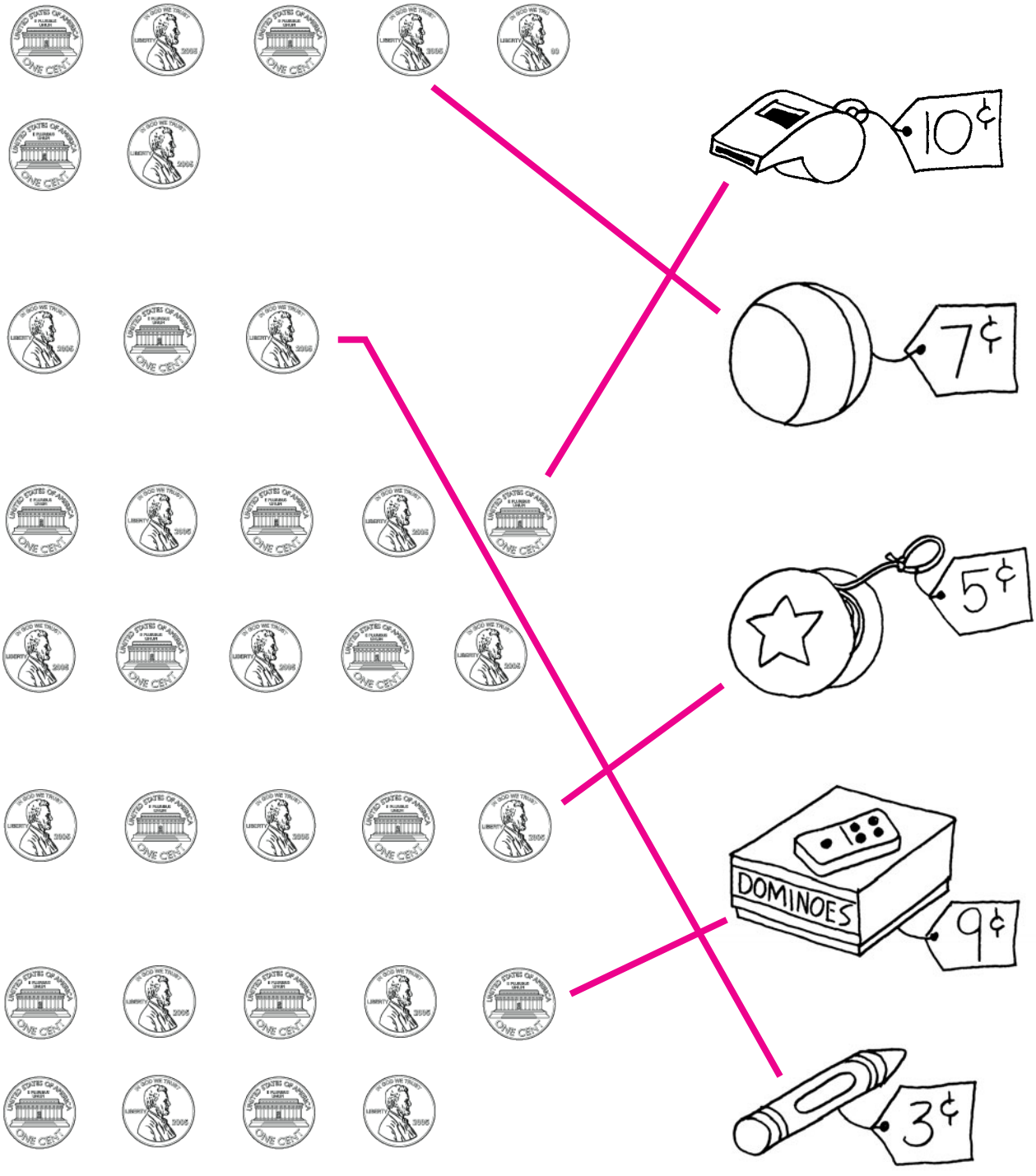

Copyright © Houghton Mifflin Company. All rights reserved.