2–1 Name _____

Challenge

School Days

Write how many in each group. Ring how many in all.

1.

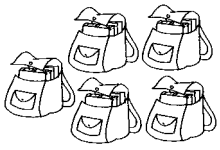

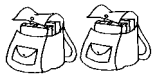

☐ ☐ 6 7 8

2.

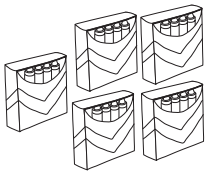

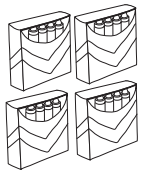

☐ ☐ 7 8 9

3.

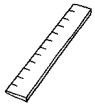

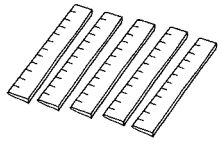

☐ ☐ 6 8 10

4.

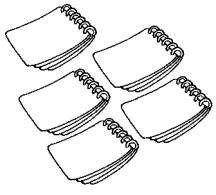

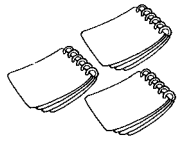

☐ ☐ 5 8 9

Copyright © Houghton Mifflin Company. All rights reserved.

2–1 Name _____

Challenge

School Days

Write how many in each group. Ring how many in all.

1. 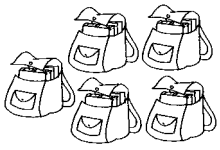 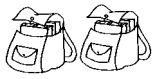

5 2

6 7 8

2. 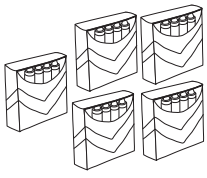 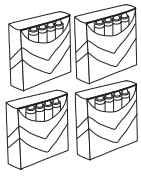

5 4

7 8 9

3. 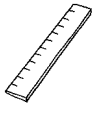 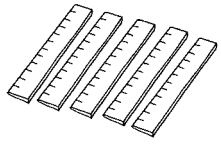

1 5

6 8 10

4. 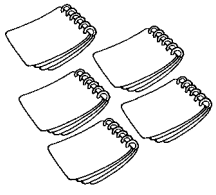 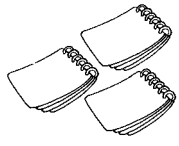

5 3

5 8 9

Copyright © Houghton Mifflin Company. All rights reserved.