Name _____ Date _____

Challenge

Exact Amounts

Find two ways to pay an exact amount for each item.
Make circle drawings of money values to show the coins.

1. 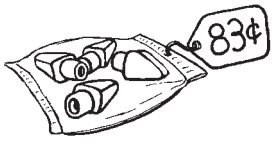

Way 1	
Way 2	

2. 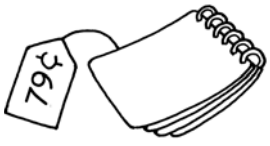

Way 1	
Way 2	

3. 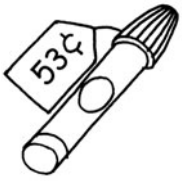

Way 1	
Way 2	

4. 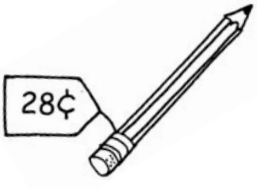

Way 1	
Way 2	

Copyright © Houghton Mifflin Company. All rights reserved.

Name _____ Date _____

Challenge

Exact Amounts

Find two ways to pay an exact amount for each item.
Make circle drawings of money values to show the coins.

Possible answers shown.

1. 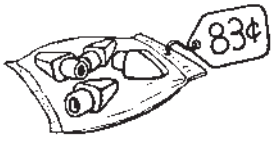

Way 1	25¢ 25¢ 25¢ 5¢ 1¢ 1¢ 1¢
Way 2	25¢ 25¢ 10¢ 10¢ 10¢ 1¢ 1¢ 1¢

2. 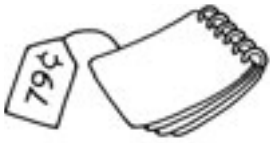

Way 1	25¢ 25¢ 25¢ 1¢ 1¢ 1¢ 1¢
Way 2	25¢ 25¢ 10¢ 10¢ 5¢ 1¢ 1¢ 1¢ 1¢

3. 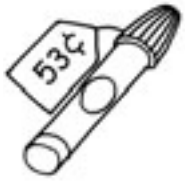

Way 1	25¢ 25¢ 1¢ 1¢ 1¢
Way 2	25¢ 10¢ 10¢ 5¢ 1¢ 1¢ 1¢

4. 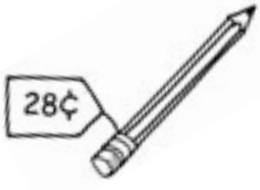

Way 1	25¢ 1¢ 1¢ 1¢
Way 2	10¢ 10¢ 5¢ 1¢ 1¢ 1¢

Copyright © Houghton Mifflin Company. All rights reserved.