 Name _____

Challenge

What Can I Buy?

Look at the amount on the price tag.
You must use both nickels and pennies to pay for each item. Draw the nickels and pennies you would use.

Amount	Nickels 5¢	Pennies 1¢
1. 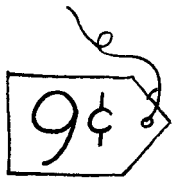		
2. 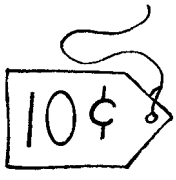		
3. 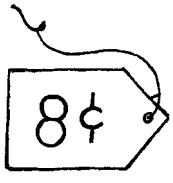		
4. 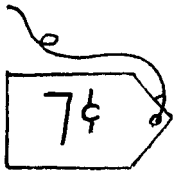		

5. **Write About It** Would you rather use mostly pennies or mostly nickels to pay for something you want to buy?

_____

_____

Copyright © Houghton Mifflin Company. All rights reserved.

 Name _____

Challenge

What Can I Buy?

Look at the amount on the price tag.
You must use both nickels and pennies to pay for each item. Draw the nickels and pennies you would use.

Amount	Nickels 5¢	Pennies 1¢
1. 9¢	5¢	1¢ 1¢ 1¢ 1¢
2. 10¢	5¢	1¢ 1¢ 1¢ 1¢ 1¢
3. 8¢	5¢	1¢ 1¢ 1¢
4. 7¢	5¢	1¢ 1¢

5. **Write About It** Would you rather use mostly pennies or mostly nickels to pay for something you want to buy?

Answers may vary.

Copyright © Houghton Mifflin Company. All rights reserved.