Name _____

Challenge

Pictures and Numbers

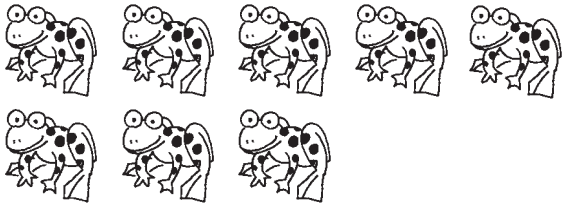

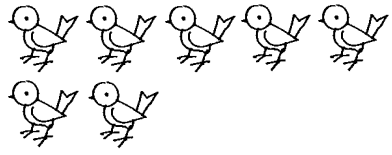

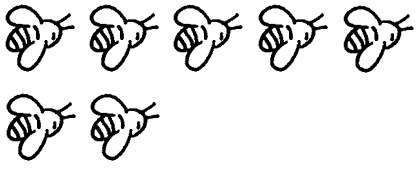

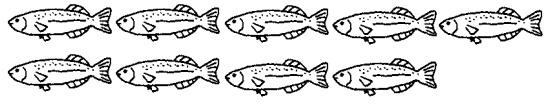

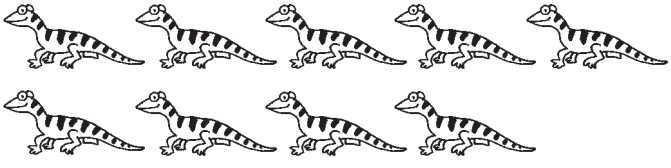

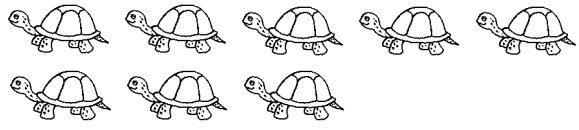

Count how many in each set.

Write the number under the set.

Draw lines to match sets with the same number.

Copyright © Houghton Mifflin Company. All rights reserved.

Challenge

Name _____

Pictures and Numbers

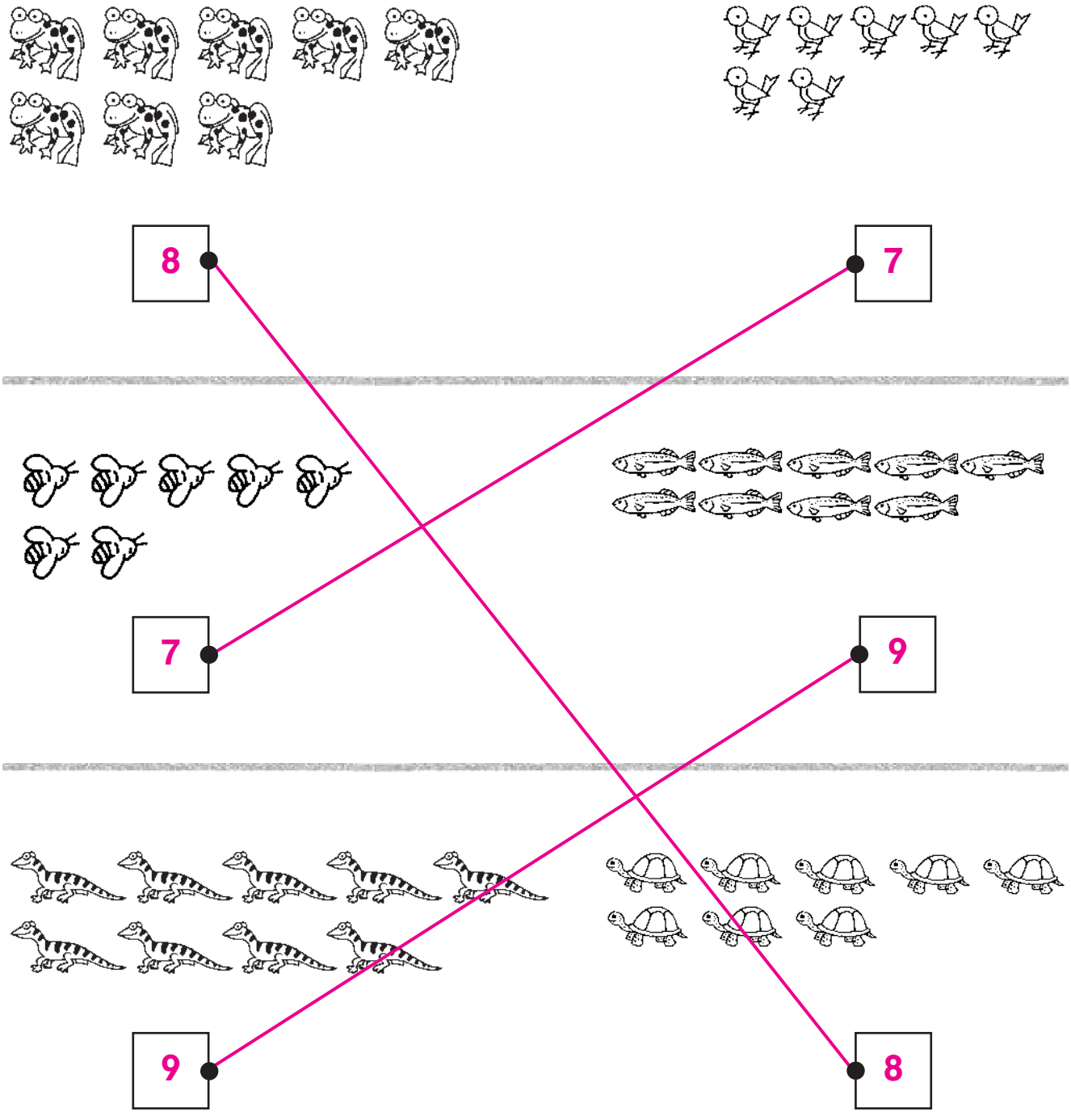

Count how many in each set.

Write the number under the set.

Draw lines to match sets with the same number.