Name _____

13 and 14

1

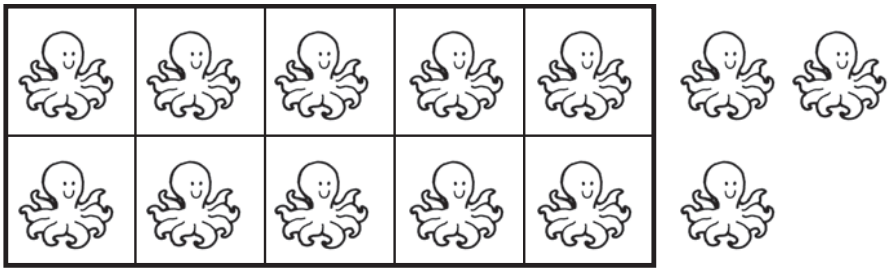

_____

_____

2

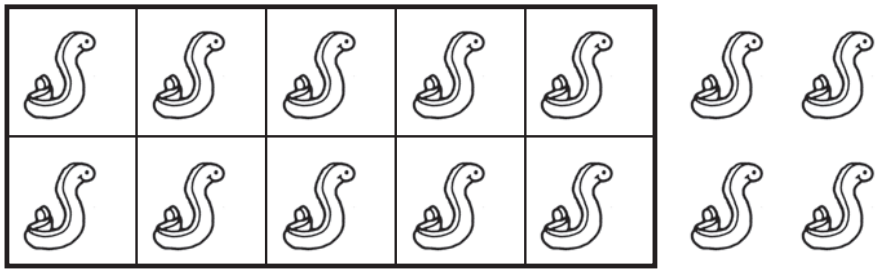

_____

_____

3

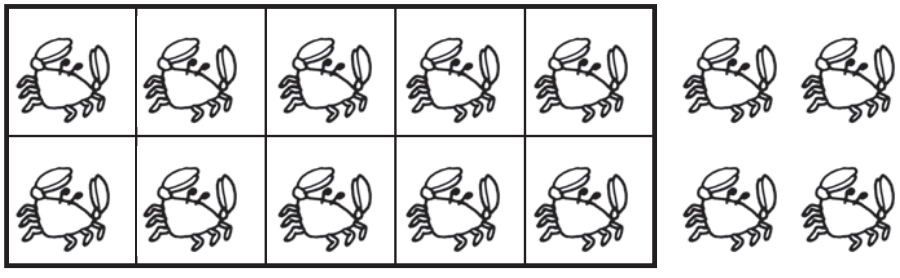

_____

_____

4

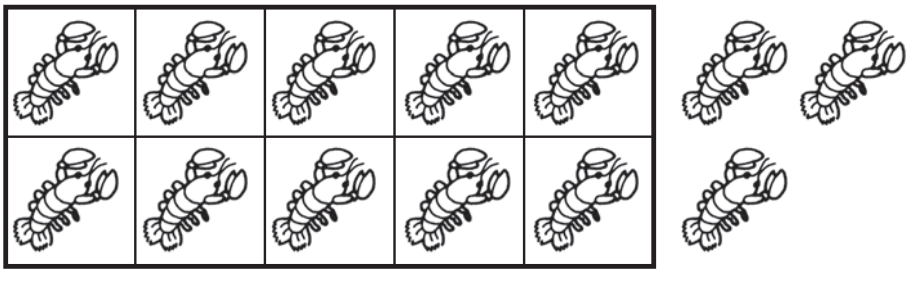

_____

_____

Directions: 1–4 Count the number of items. Write the number.

Copyright © Houghton Mifflin Company. All rights reserved.

Name _____

13 and 14

1

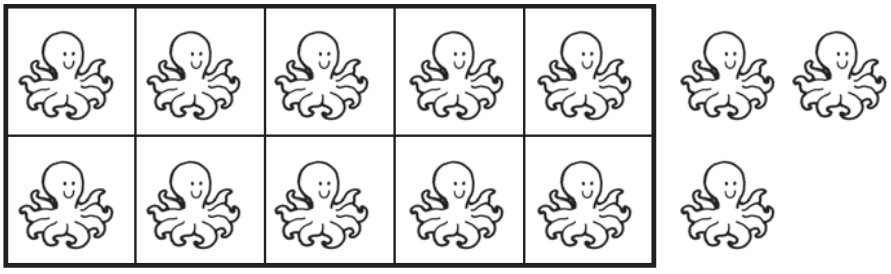

13

2

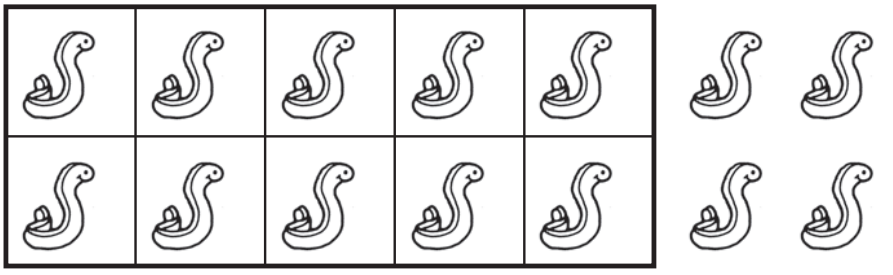

14

3

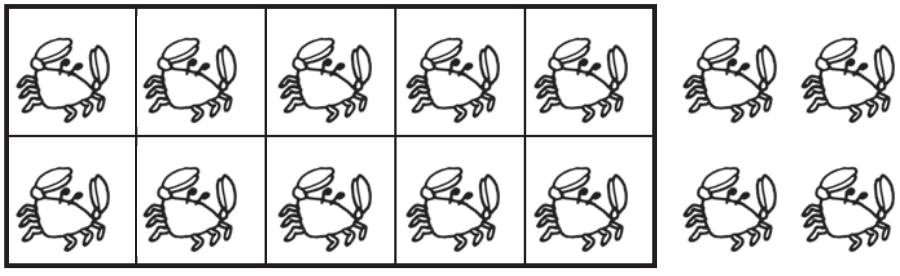

14

4

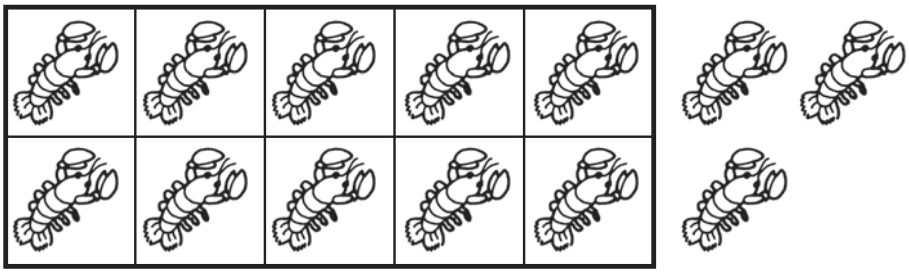

13

Directions: 1–4 Count the number of items. Write the number.

Copyright © Houghton Mifflin Company. All rights reserved.