Name _____

Leftovers!

1

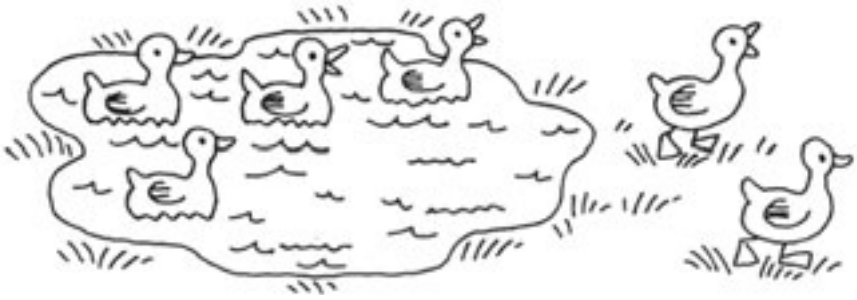

_____

_____

2

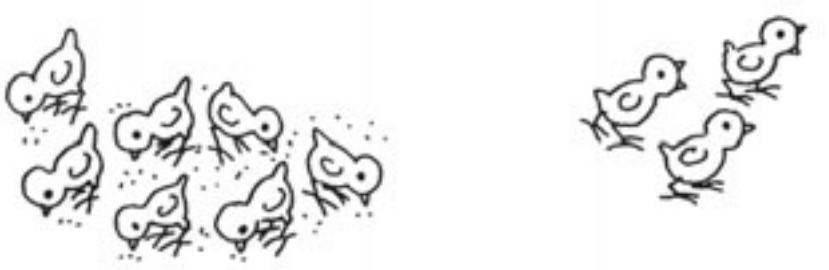

_____

_____

3

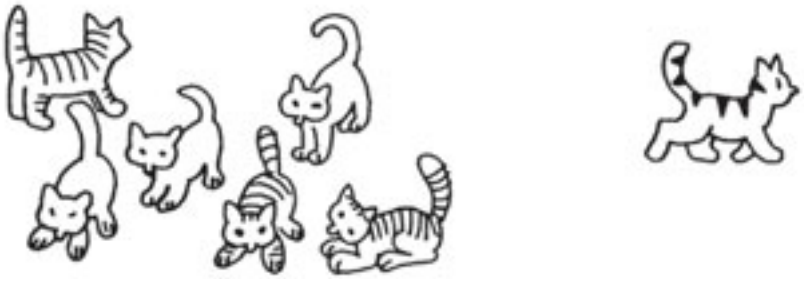

_____

_____

4

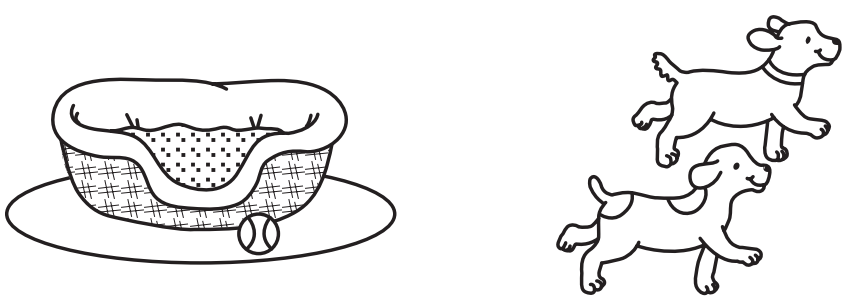

_____

_____

Directions: 1–4 Count how many in all. Cross out the ones that are leaving. Write how many are left.

Copyright © Houghton Mifflin Company. All rights reserved.

Name _____

Leftovers!

1

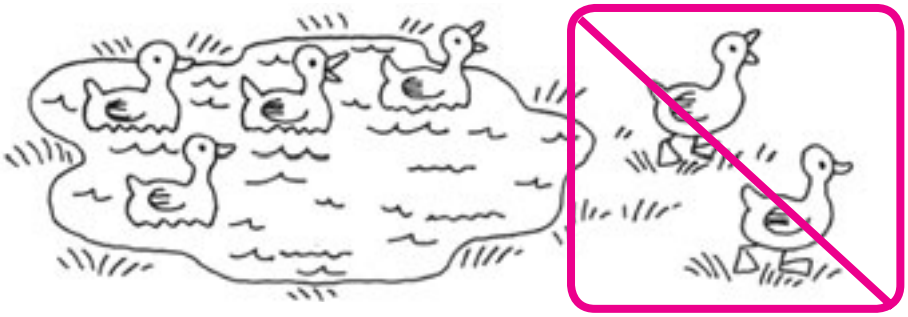

4

2

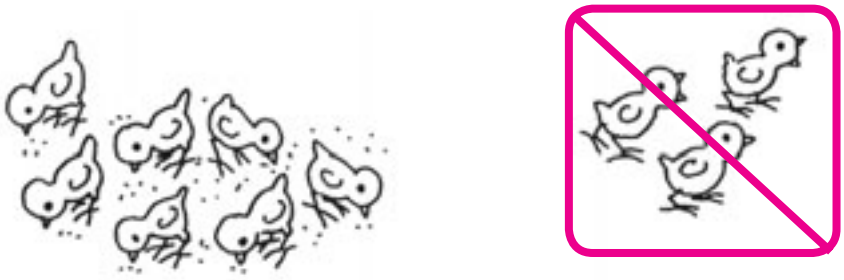

7

3

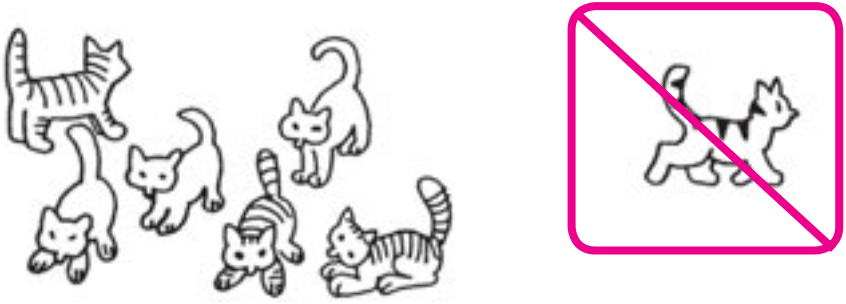

6

4

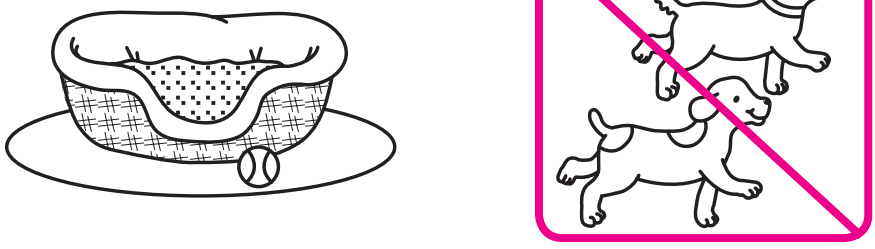

0

Directions: 1–4 Count how many in all. Cross out the ones that are leaving. Write how many are left.

Copyright © Houghton Mifflin Company. All rights reserved.