Name _____

All Together Now!

1

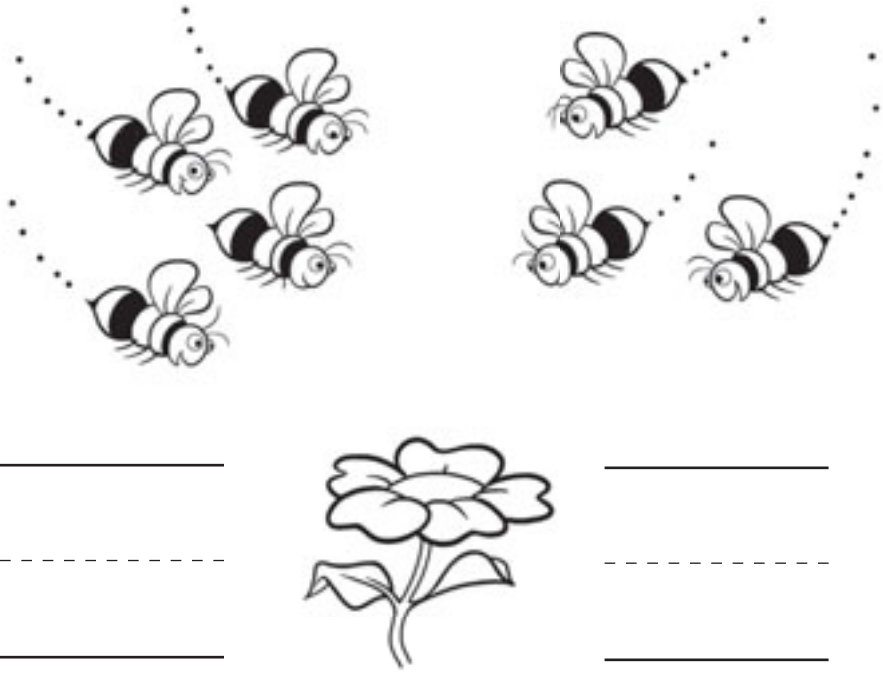

_____ _____

_____ _____

_____ _____

2

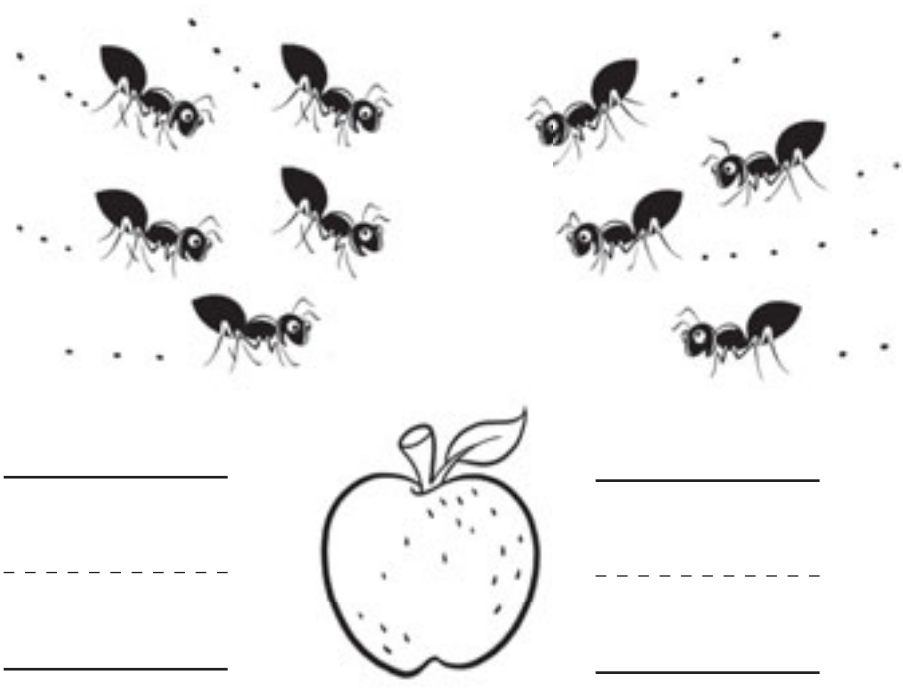

_____ _____

_____ _____

_____ _____

Directions: 1–2 Write the number of each group of bugs. Then write how many in all.

Copyright © Houghton Mifflin Company. All rights reserved.

Name _____

All Together Now!

1

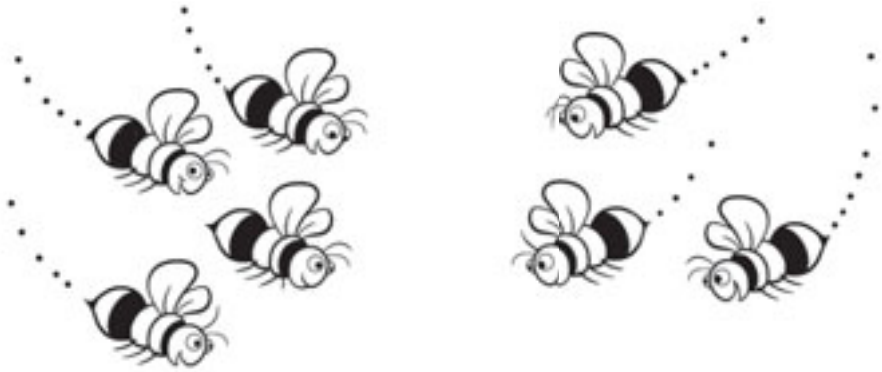

4 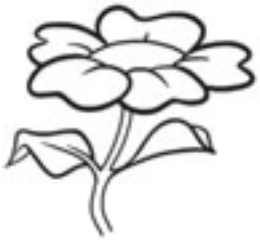 3

7

2

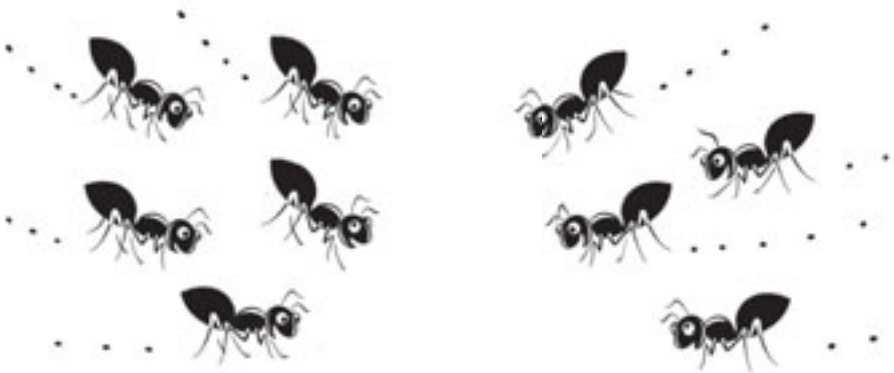

5 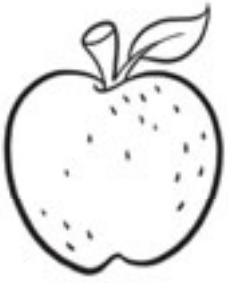 4

9

Directions: 1–2 Write the number of each group of bugs. Then write how many in all.

Copyright © Houghton Mifflin Company. All rights reserved.