

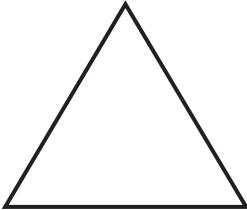









How Many Figures?


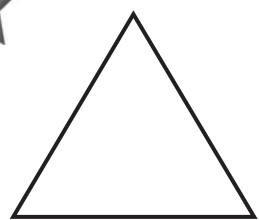








  _____ _____ _____	  _____ _____ _____
  _____ _____ _____	  _____ _____ _____

Directions: 1–4 Count the figures. Write the correct number for each figure.

How Many Figures?



  _____ 4 _____	  _____ 2 _____
  _____ 2 _____	  _____ 5 _____

Directions: 1-4 Count the figures. Write the correct number for each figure.