Name _____

On Location

1

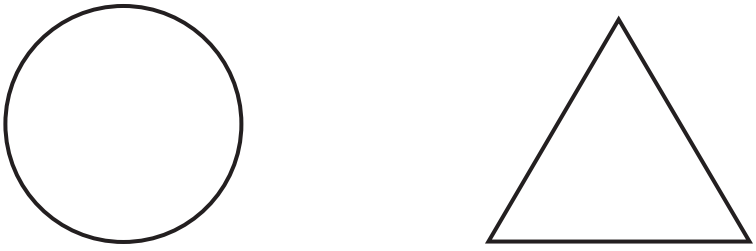

before

2

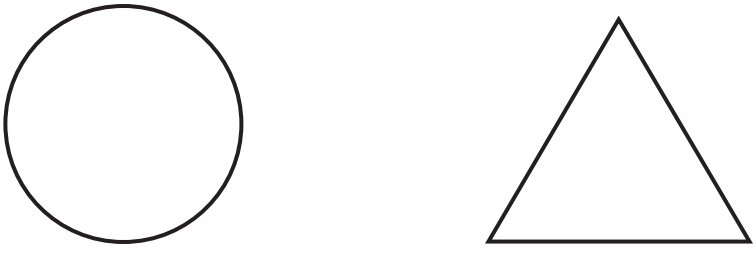

between

3

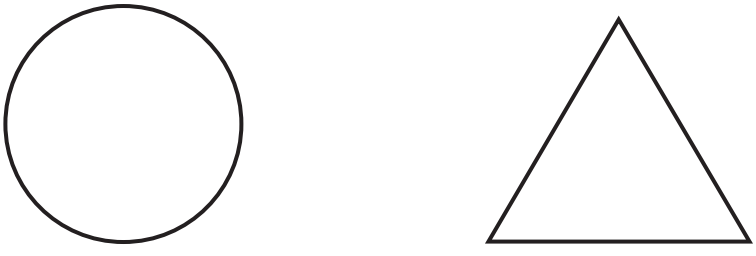

after

Directions: 1–3 Draw a square to show position.

Copyright © Houghton Mifflin Company. All rights reserved.

Name _____

On Location

1

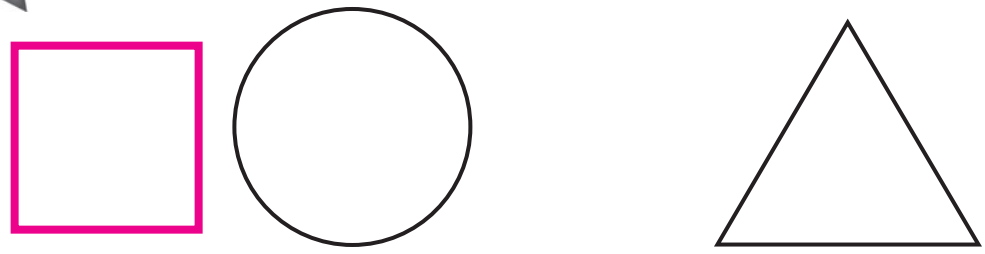

before

2

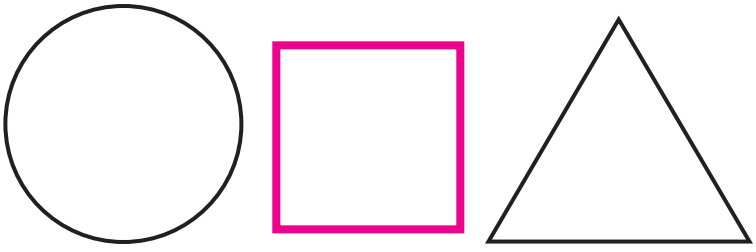

between

3

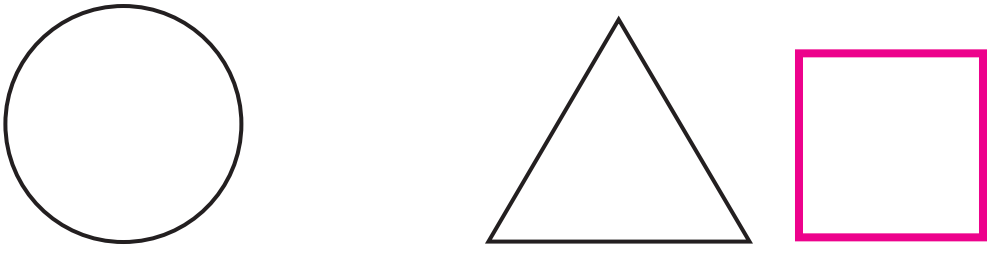

after

Directions: 1–3 Draw a square to show position.

Copyright © Houghton Mifflin Company. All rights reserved.