Numbers 10 through 15

TAKS Objective 1
TEKS 1.1D

Count. Write the number.

Stickers for Sale

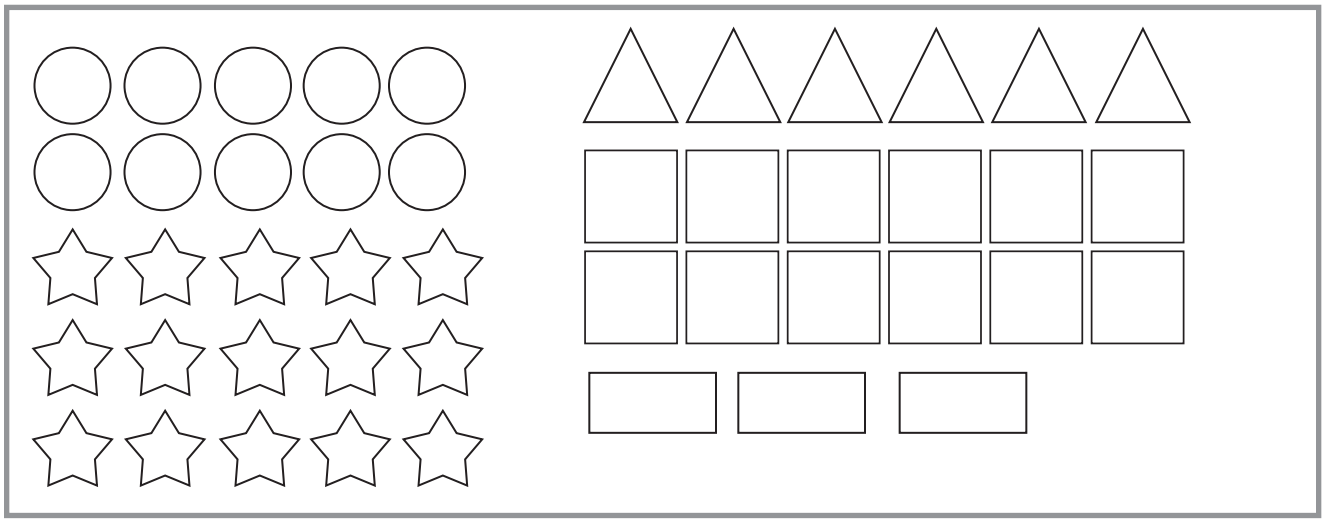

1. Matt wants ▭.
   How many can he get?
   _____ ▭

2. Sara wants △.
   How many can she get?
   _____ △

3. Sam wants ☆.
   How many can he get?
   _____ ☆

4. Mary wants ▭.
   How many can she get?
   _____ ▭

5. Chu wants ○ and .
   How many stickers can he get?
   _____ ○ △

6. June wants ☆ and ▭.
   How many stickers can she get?
   _____ ☆ ▭

Copyright © Houghton Mifflin Company. All rights reserved.
Use with text pages 39–40.